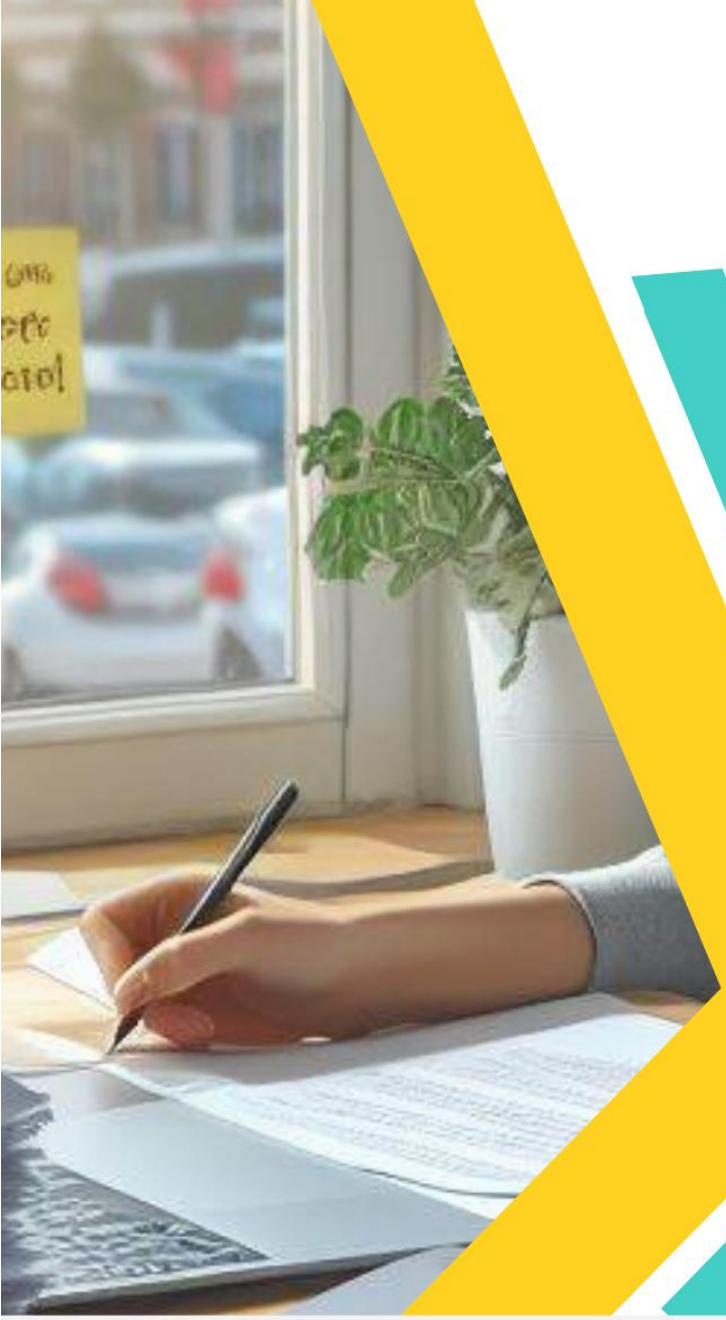

UNICUS OLYMPIADS

#UnicusIsUnique

Sample Paper

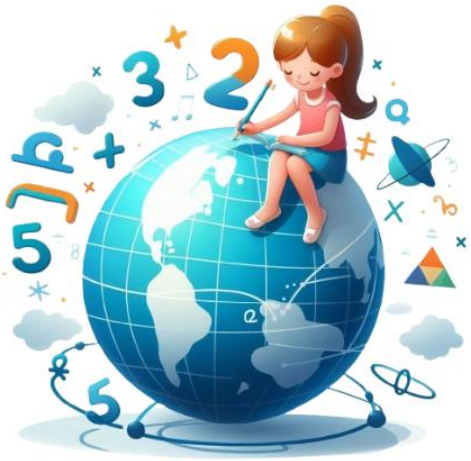

Class 3

Unicus Global Knowledge Explorer (UGKE)

Time: 60 minutes

Pattern and Marking Scheme			
Section	**Total Questions**	**Marks per Question**	**Total Marks**
Classic Section	30	1	30
Scholar Section	**10**	2	20
Grand Total	**40**		**50**

Classic Section (Each Question is of 1 Mark)

1. Max and Lily were visiting Dubai. Max asked, “What’s that super tall building?” Lily replied, “That’s the _____!”

a. 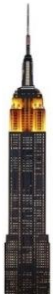

Empire State Building

b. 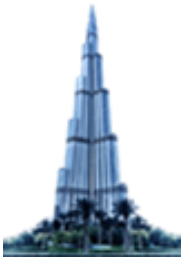

Burj Khalifa

c. 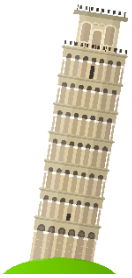

The Leaning Tower

d. 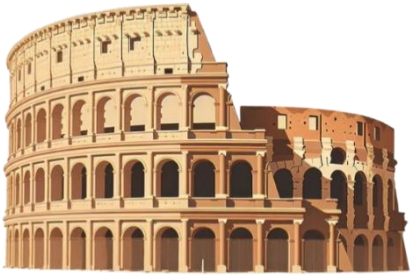

The Colosseum

---

2. Identify which place is the best choice if you get lost in a city.

a. A police station
b. A random shop
c. A Hospital
d. A playground

3.

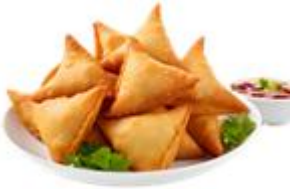

Identify this famous Indian dish in the below image.

a. Pani Puri
b. Vada-Pav
c. Samosas
d. Pav-Bhaji

---

4. Which famous monument in New York was a gift from France?

a. 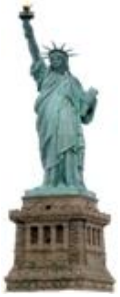

b. 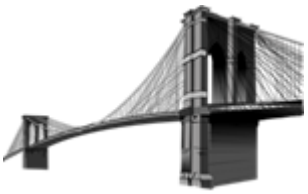

c. 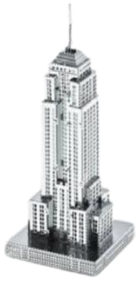

d. 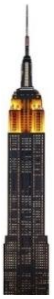

5.

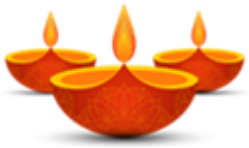

Which festival is known as the 'Festival of Lights'?

a. Rio Carnival
b. Diwali
c. Chinese New Year
d. Thanksgiving

---

6. Match the following:

	Column I		**Column II**
1.	Hot Air Balloon	A.	Floating in the sky
2.	Submarine	B.	Moving underwater
3.	Cable Car	C.	Traveling over mountains

a. 1-B, 2-C, 3-A
b. 1-A, 2-B, 3-C
c. 1-C, 2-A, 3-B
d. 1-A, 2-C, 3-B

---

7. Tom saw water quickly flooding his street. What is this called?

a. A tsunami
b. A flood
c. A hurricane
d. A cyclone

---

8. Which of the following is used to climb steep mountains?

a. Harness
b. Kayak
c. Bicycle
d. Tent

9.

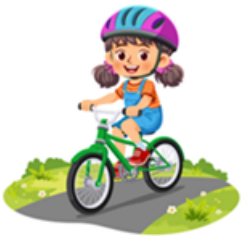

This girl is riding the bicycle. Why are bicycles considered eco-friendly?

a. They don't use fuel
b. They are faster than cars
c. They are colourful
d. They are cheap

---

10. Fill in the blank:
A thermometer helps us measure _____.

a. temperature
b. height
c. speed
d. weight

---

11. Oliver saw a picture of a giant triangle-shaped building in Egypt. Identify this building from the images given below.

a. 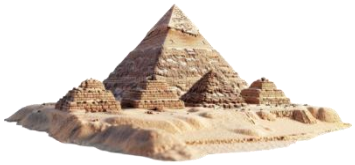

b. 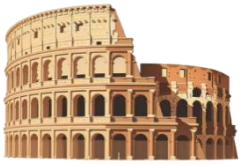

c. 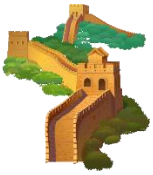

d. 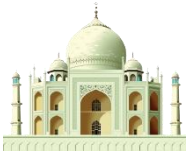

---

12. Lucas saw a man wearing a kilt playing bagpipes in Scotland. What is a kilt?

a. A type of skirt
b. A type of hat
c. A type of shirt
d. A type of shoe

13.

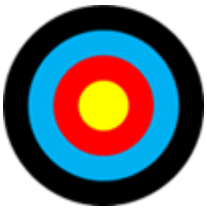

What is the main target in archery competitions?

a. Outer Circle
b. Bullseye
c. Colour Bands
d. Inner Circle

---

14. Which planet is closest to the Sun?

a. Venus
b. Mercury
c. Mars
d. Jupiter

---

15. What is the best way to travel across a dense jungle?

a. 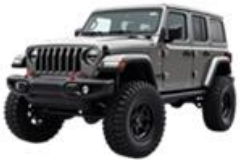
b. 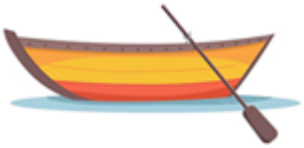
c. 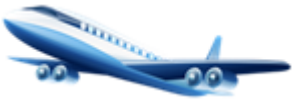
d. 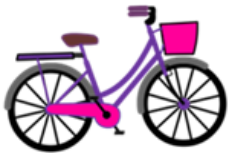

---

16. Which animal can look like a rock, coral, or even sand to hide from predators?

a. Starfish
b. Octopus
c. Seahorse
d. Crab

---

17. What is the name of the tallest mountain in the world?

a. Mount Everest
b. K2
c. Denali
d. Mount Fuji

---

18. Which object is used to carry astronauts into space?

a. A submarine
b. A space shuttle
c. A race car
d. A bicycle

19.

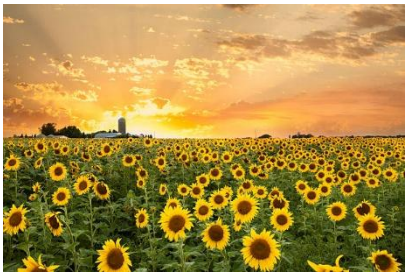

Why do sunflowers turn their heads to follow the sun?

a. To collect sunlight
b. To scare away birds
c. To talk to other sunflowers
d. To catch raindrops

---

20. Which athlete is known as "Lightning Bolt"?

a. Usain Bolt
b. Carl Lewis
c. Mo Farah
d. Tyson Gay

---

21. What do fitness trainers help people with?

a. Learning math
b. Staying healthy
c. Writing stories
d. Singing

---

22. Arrange the stages of a bird building a nest:

A. Collects materials
B. Shapes the nest
C. Adds soft layers
D. Lays eggs

a. A-B-C-D
b. B-A-C-D
c. A-C-B-D
d. D-A-B-C

23.

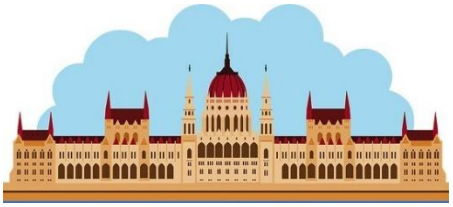

Identify this:
Largest building in Hungary

a. Hungarian State Opera House
b. Parliament Building
c. Matthias Church
d. Buda Castle

---

24. A concert hall needs better sound quality. Who would design the perfect acoustics?

a. An architect
b. A musician
c. A sound engineer
d. A historian

25.

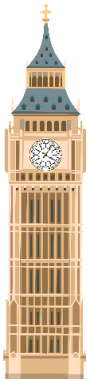

Liam saw the giant clock tower in London. What is this landmark called?

a. Big Ben
b. Eiffel Tower
c. Leaning Tower of Pisa
d. Sydney Opera House

---

26. What is the movement of tectonic plates most likely to cause?

a. Thunderstorms
b. Earthquakes
c. Tornadoes
d. Volcanoes

---

27. The Great Wall of China was built for what purpose?

a. Defence
b. Farming
c. Trade
d. Art

28.

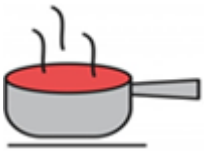

What is the safest way to handle the hot pan shown in the below image?

a. Use oven mitts
b. Touch it quickly
c. Blow on it
d. Pick it up with a towel

29.

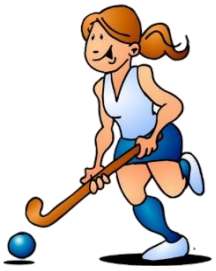

What do you call a goal scored in the game shown below?

a. Hit
b. Goal
c. Strike
d. Score

---

30. What is the role of police dogs?

a. Catch criminals
b. Teach other dogs
c. Drive police cars
d. Sell dog biscuits

Scholar Section (Each Question is of 2 Marks)

31.

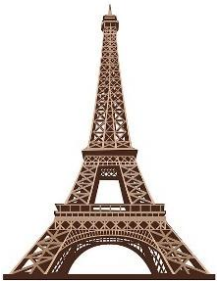

What material is the Eiffel Tower mainly made of?

a. Wood
b. Iron
c. Stone
d. Glass

---

32. Match the following:

	Column I		Column II
1.	Steering Wheel	A.	Driving
2.	Traffic Light	B.	Controlling road movement
3.	Periscope	C.	Seeing far

a. 1-B, 2-C, 3-A
b. 1-A, 2-B, 3-C
c. 1-C, 2-A, 3-B
d. 1-A, 2-C, 3-B

---

33. Camel racing is a famous sport of which region of the world?

a. Americas
b. Asia
c. Middle-East
d. Australia

34.

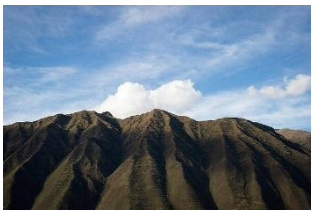

What is the name of the mountain range that forms the backbone of South America?

a. Rocky Mountains
b. Andes Mountains
c. Himalayas
d. Appalachian Mountains

---

35. Fill in the blank:
The _____ is the fastest fish in the ocean, reaching speeds of over 60 mph.

a. tuna
b. sailfish
c. shark
d. marlin

---

36. Olivia watched a shadow show where people moved behind a screen to tell a story. What is this form of theatre called?

a. Shadow Puppetry
b. Marionette Show
c. Puppet Theatre
d. Kabuki

---

37. Which insect looks just like a green leaf to hide from predators?

a. Leaf insect
b. Stick bug
c. Grasshopper
d. Dragonfly

---

38. Which bird is known for cracking nuts by dropping them onto hard surfaces?

a. 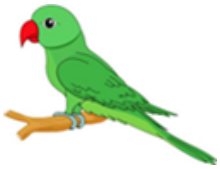
b. 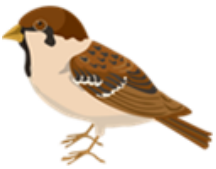
c. 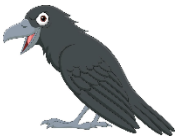
d. 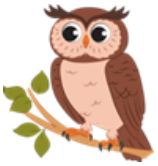

---

39. A scientist creates a new type of plastic that disappears after 10 days. What should it be used for?

a. Shopping bags
b. Chairs
c. Storybooks
d. Metal bridges

40.

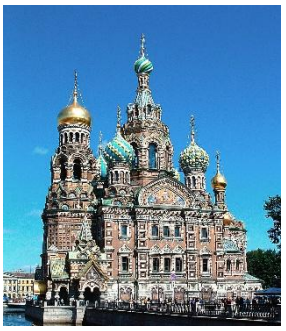

Identify this monument situated at St. Petesburg famous for its colourful, onion-shaped domes.

a. Kazan Cathedral
b. Winter Palace
c. Saint Basil's Cathedral
d. Church of the Savior on Spilled Blood

Answer Key

1.	b	2.	a	3.	c	4.	a	5.	b	6.	b	7.	b
8.	a	9.	a	10.	a	11.	a	12.	a	13.	b	14.	b
15.	a	16.	b	17.	a	18.	b	19.	a	20.	a	21.	b
22.	a	23.	b	24.	c	25.	a	26.	b	27.	a	28.	a
29.	b	30.	a	31.	b	32.	b	33.	c	34.	b	35.	b
36.	a	37.	a	38.	c	39.	a	40.	d				